HOW TO DIVIDE A RECTANGLE INTO EQUAL THIRDS

Rebecca B. Bennett

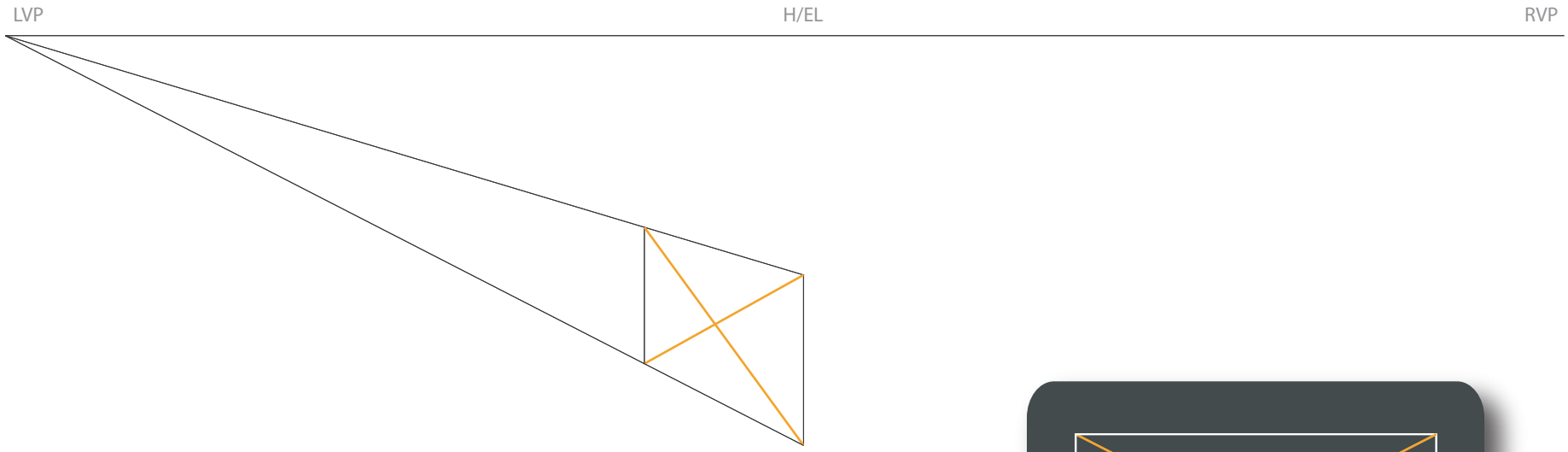

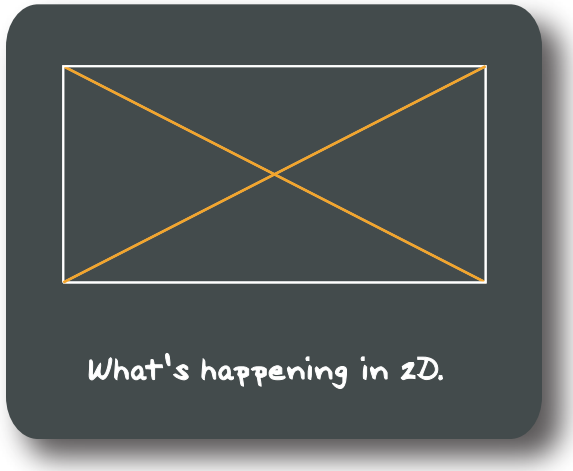

step 1
Connect the corners to find the center.

Zoom in to see detail.

HOW TO DIVIDE A RECTANGLE INTO EQUAL THIRDS

Rebecca B. Bennett

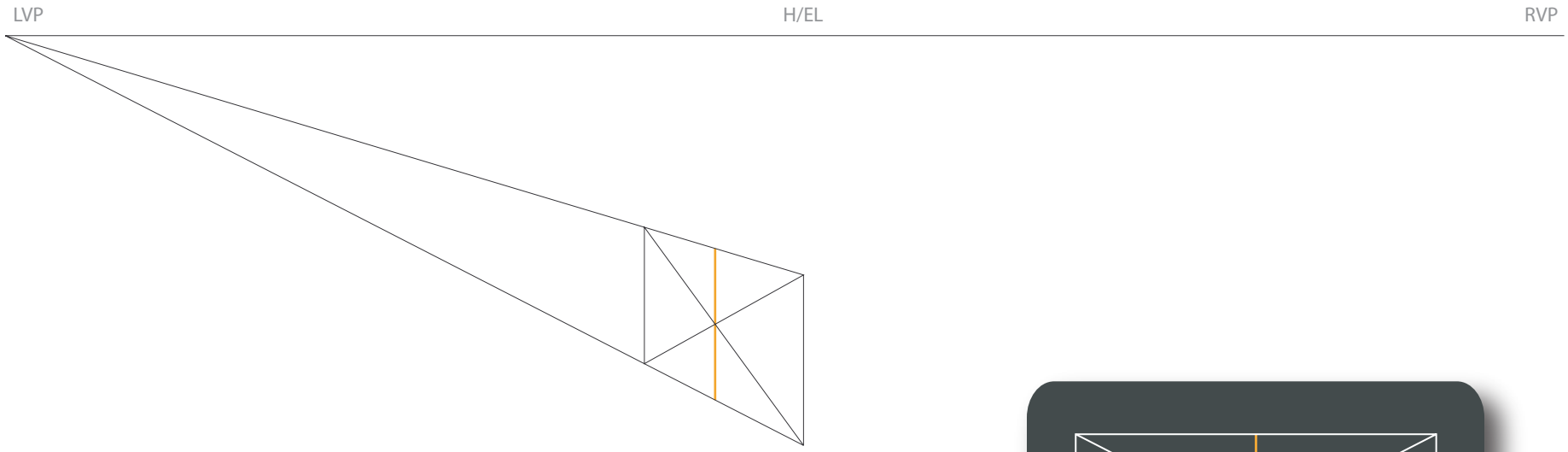

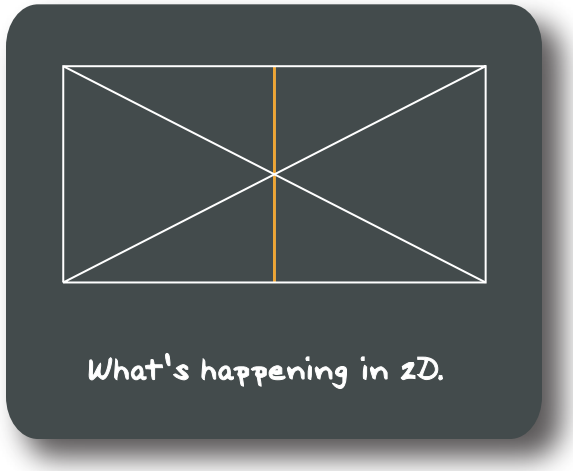

step 2
Drop a line straight down through the center.

Zoom in to see detail.

HOW TO DIVIDE A RECTANGLE INTO EQUAL THIRDS

Rebecca B. Bennett

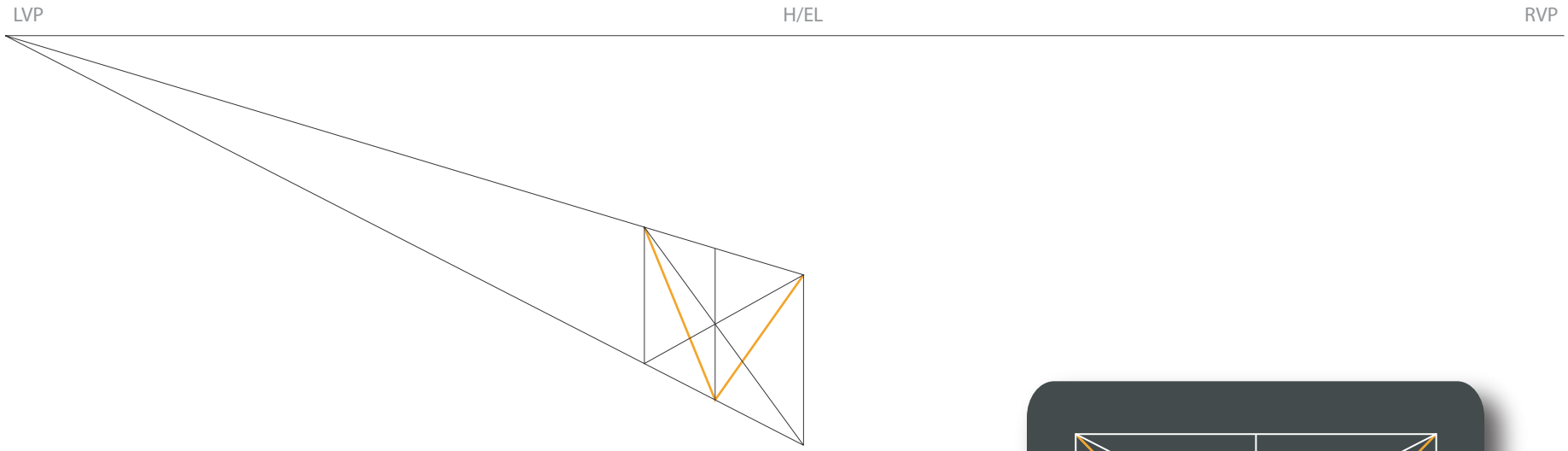

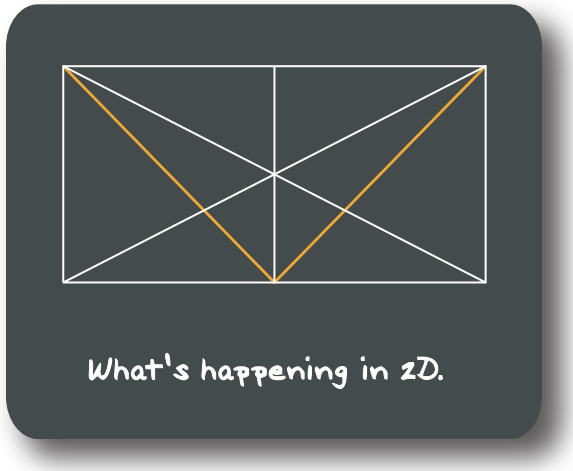

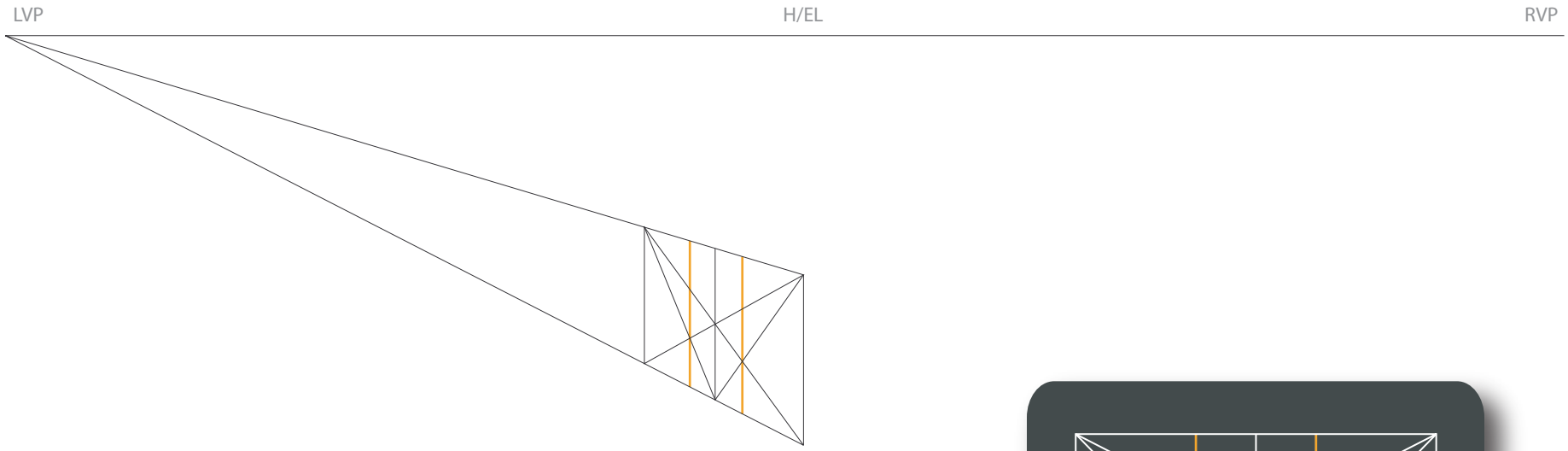

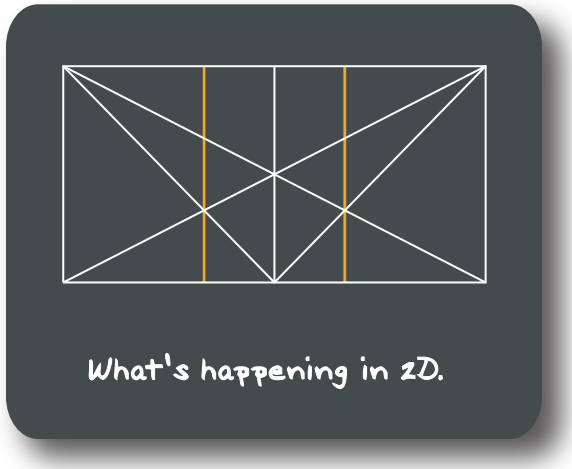

step 3
Connect the center of the bottom (or top) with the opposite corners.

Zoom in to see detail.

HOW TO DIVIDE A RECTANGLE INTO EQUAL THIRDS

Rebecca B. Bennett

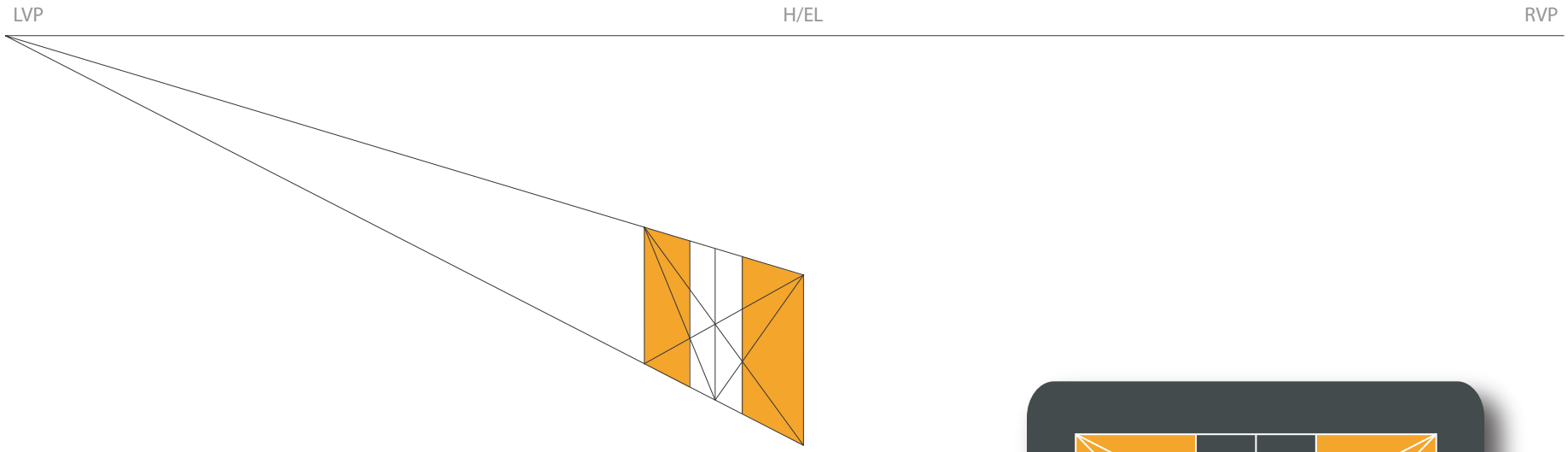

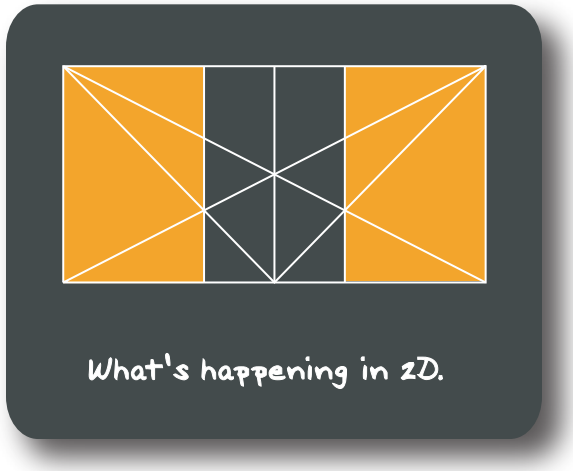

step 4
Extend vertical lines through the intersections with the "V" from step 3 and the "X" from step 1.

Zoom in to see detail.

HOW TO DIVIDE A RECTANGLE INTO EQUAL THIRDS

Rebecca B. Bennett

Zoom in to see detail.